5 Numbers from Ten to Twenty

0119CH05

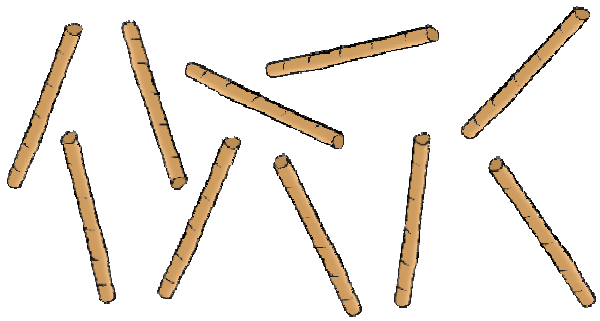

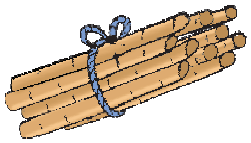

a bundle of TEN

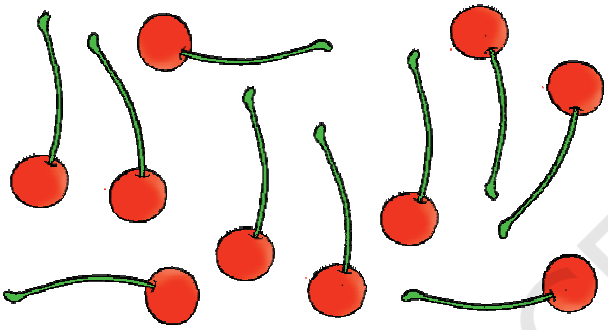

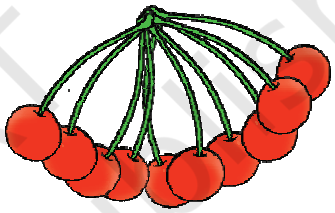

a bundle of TEN

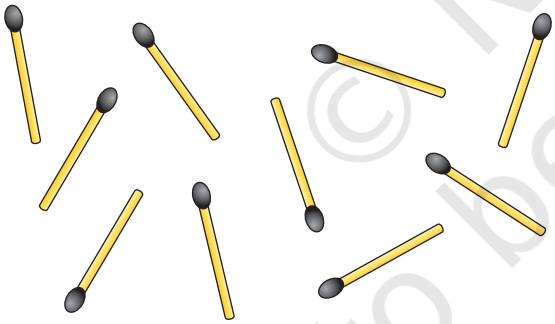

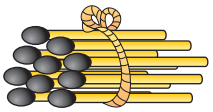

a bundle of TEN

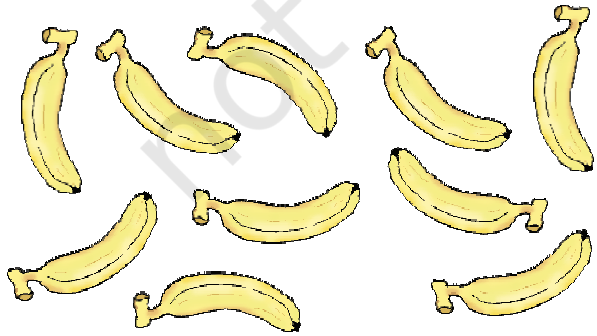

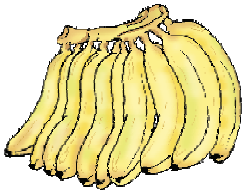

a bundle of TEN

© NCERT not to be republished

Teachers Note

Refer to page no. 142 to develop understanding of numbers from 10 to 20.

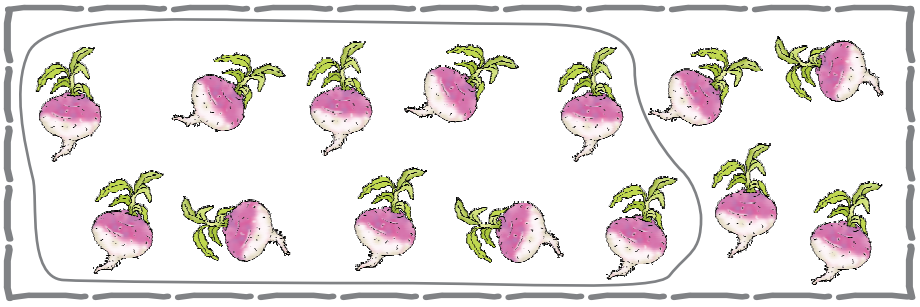

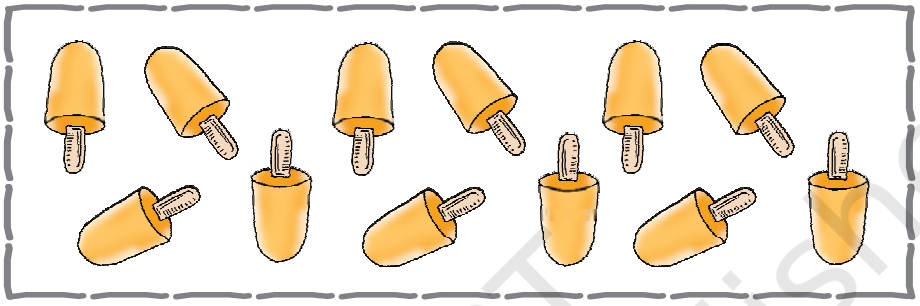

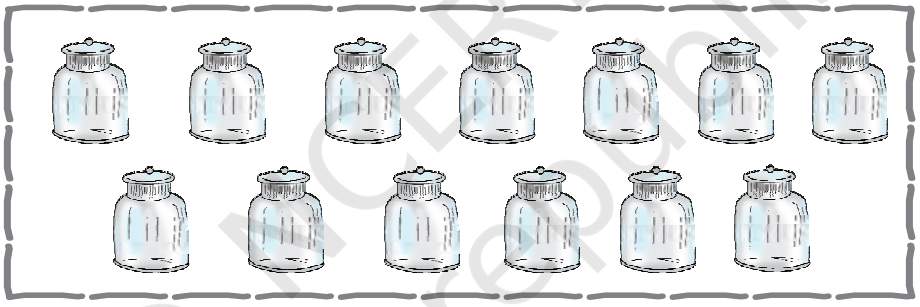

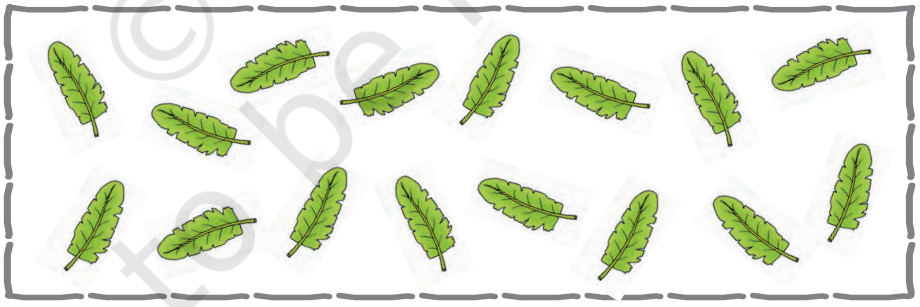

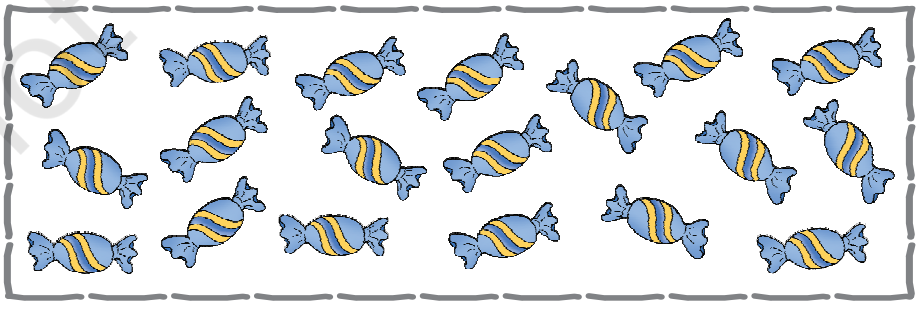

Make a group of 10.

© NCERT not to be republished

Counting from 10 to 20

Fill in the blanks.

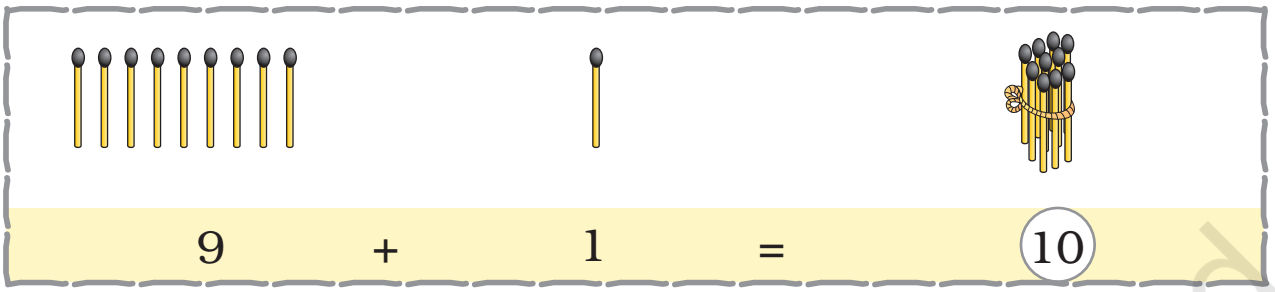

9 + 1 = 10

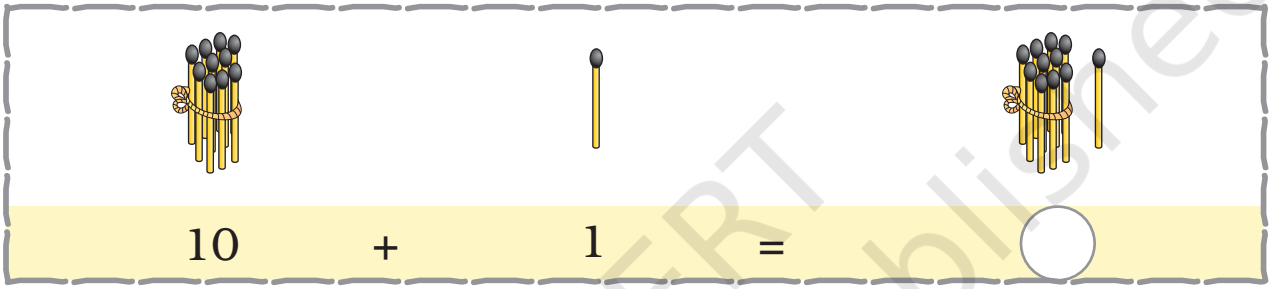

10 + 1 = ◯

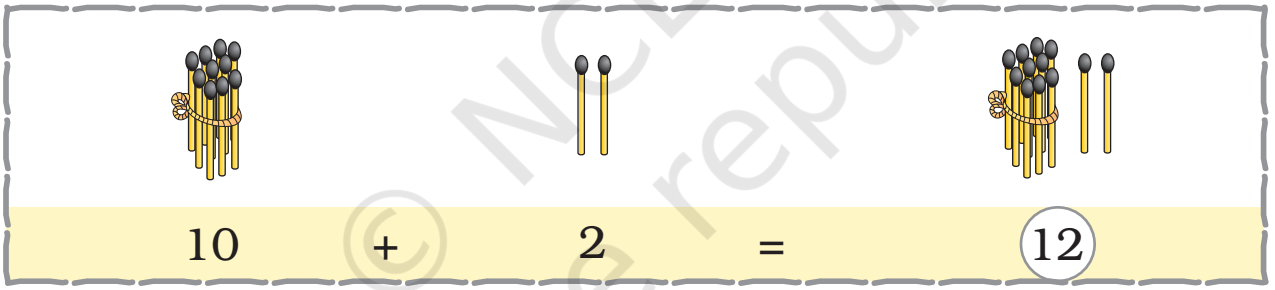

10 + 2 = 12

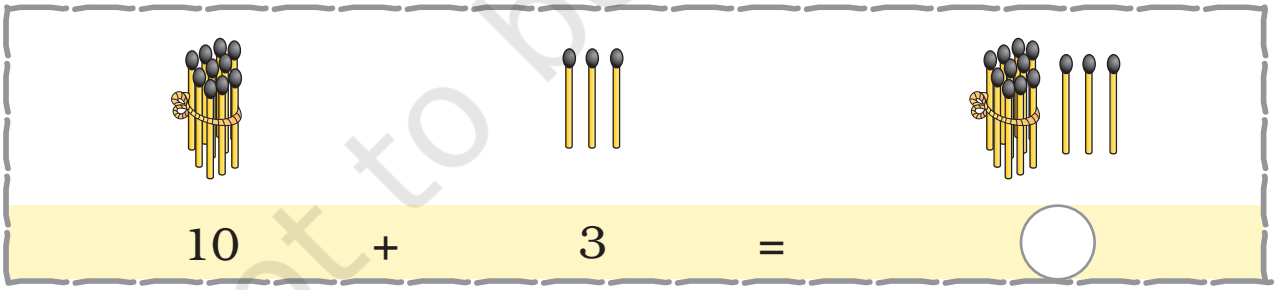

10 + 3 = ◯

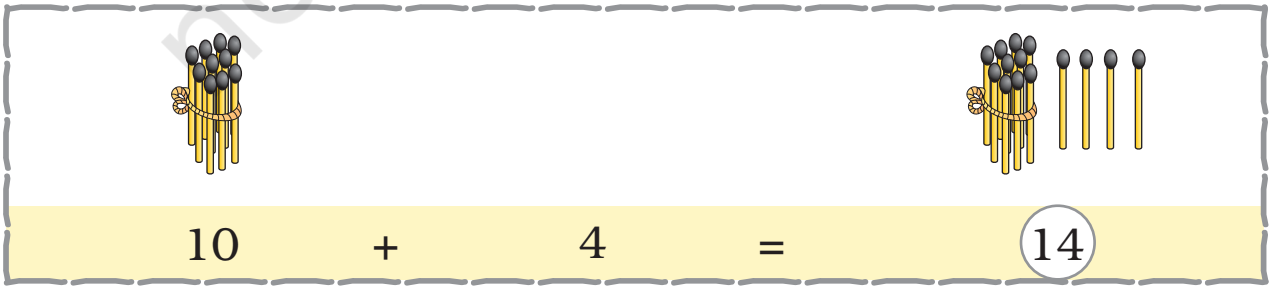

10 + 4 = 14

© NCERT not to be republished

Fill in the blanks.

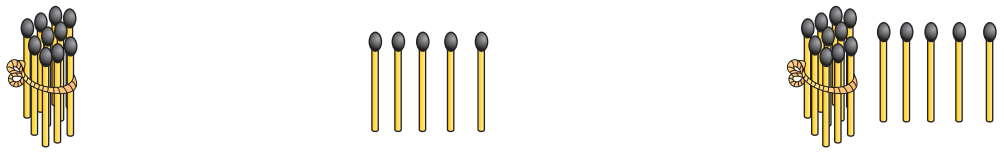

10 + 5 = 15

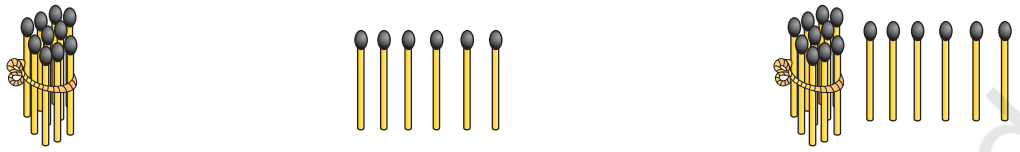

10 + 6 = ◯

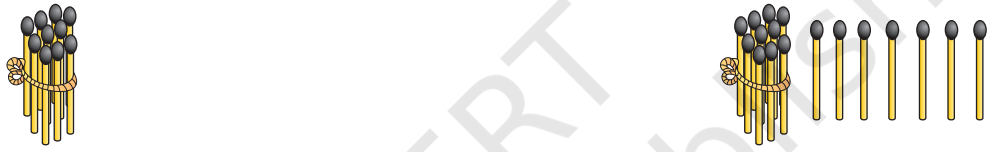

10 + 7 = 17

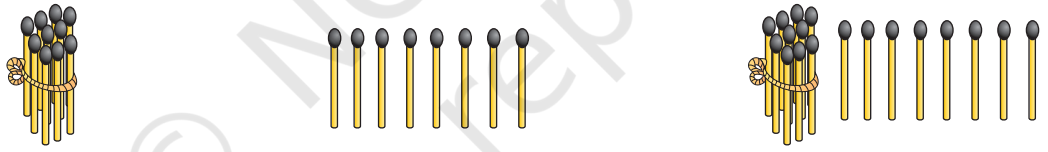

10 + 8 = ◯

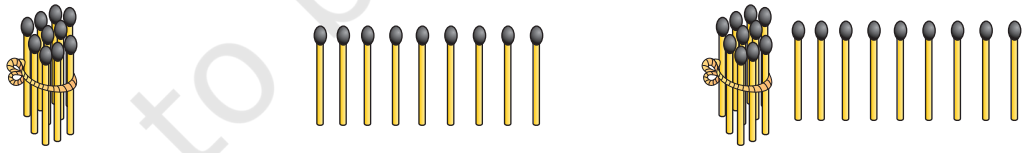

10 + 9 = 19

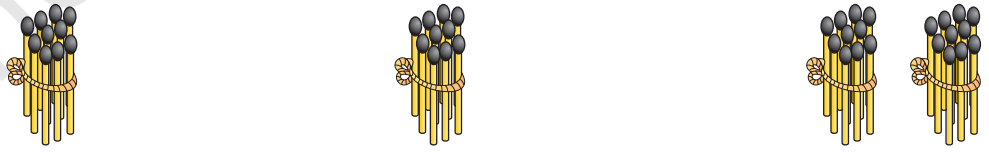

10 + 10 = 20

© NCERT not to be republished

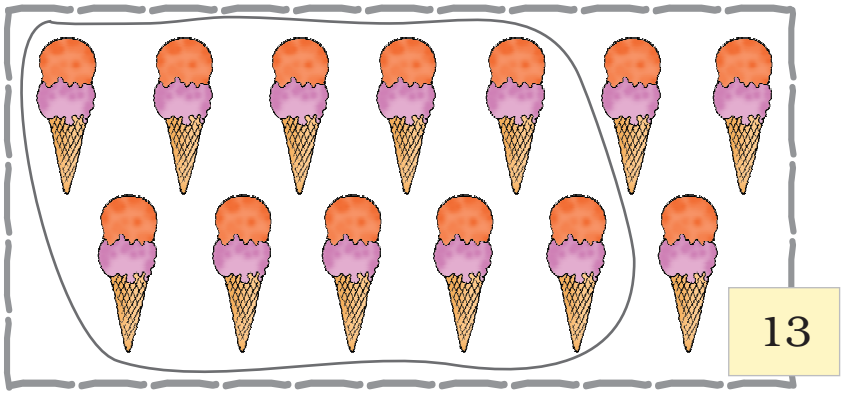

Make a group of 10 and write numbers.

13

Ten	Ones
1	3

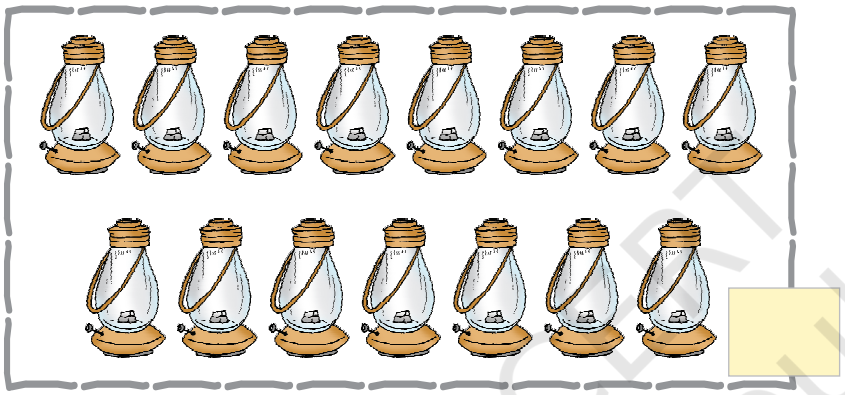

Ten	Ones

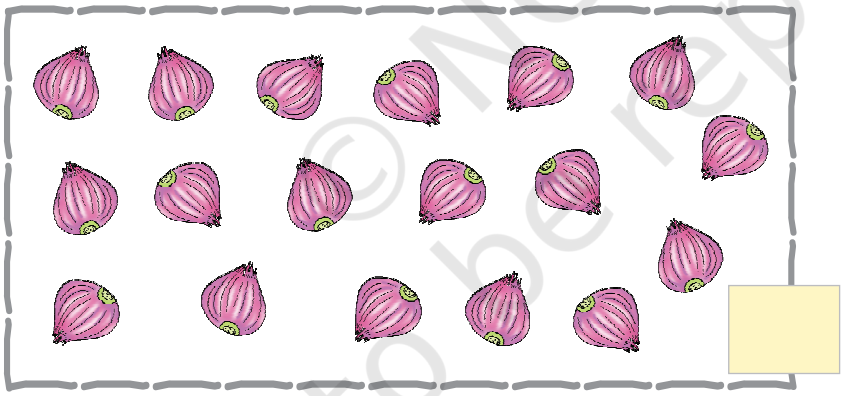

Ten	Ones

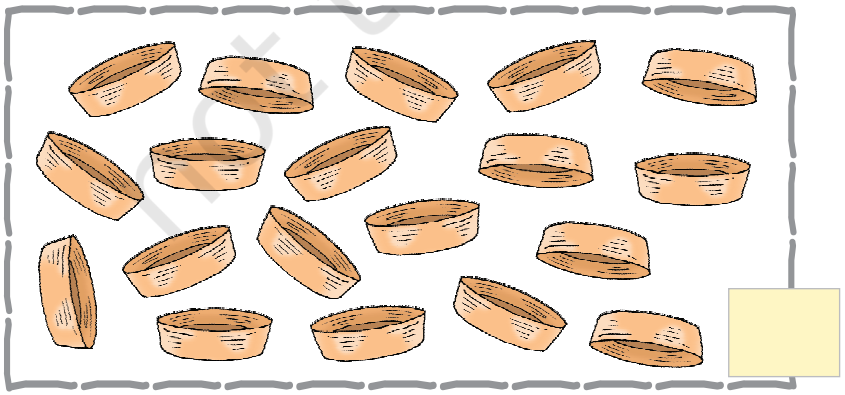

Ten	Ones

© NCERT not to be republished

Make a group of 10.

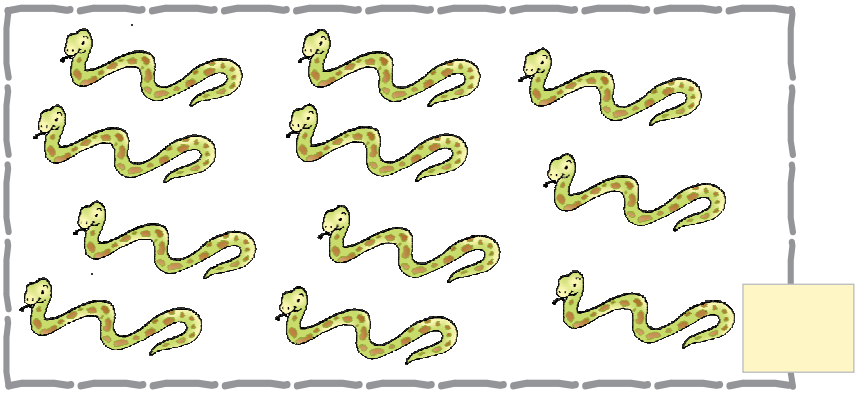

Ten	Ones

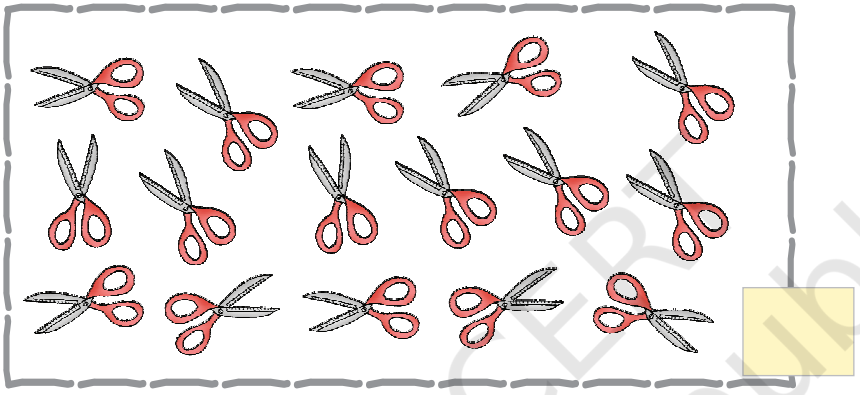

Ten	Ones

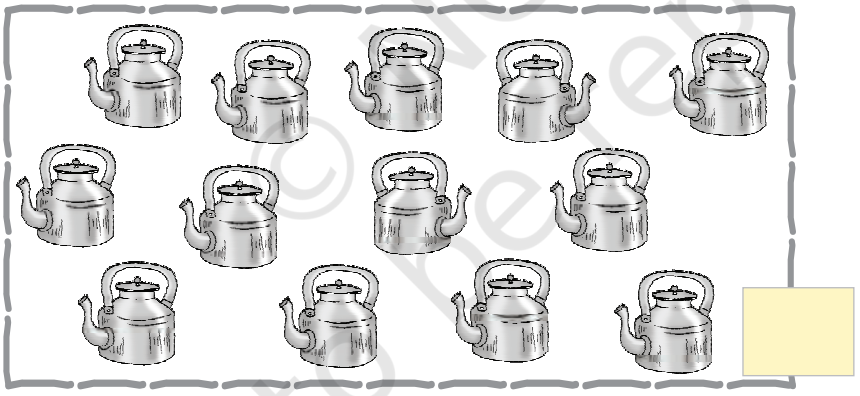

Ten	Ones

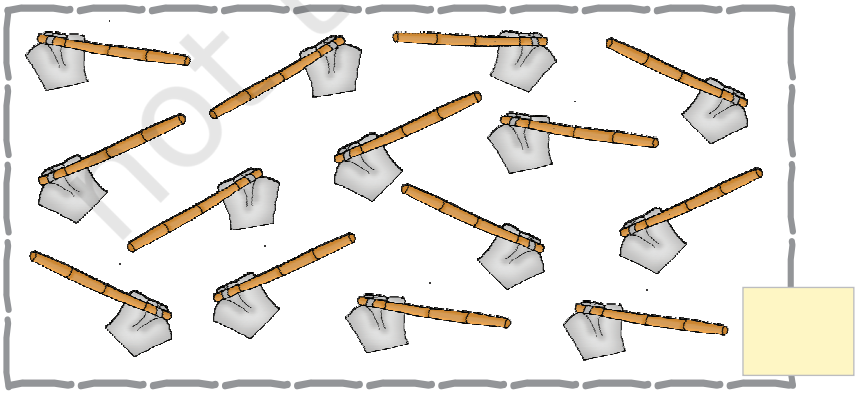

Ten	Ones

© NCERT not to be republished

Complete the table

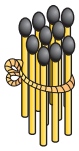

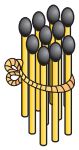

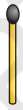

= 10

1 ten

10	10			

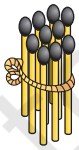

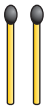

= 11

1 ten 1 one

11	11			

= 12

1 ten 2 ones

12	12			

© NCERT not to be republished

Complete the table

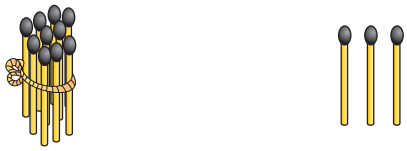

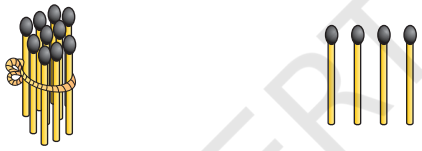

1 ten 3 ones = 13

13	13			

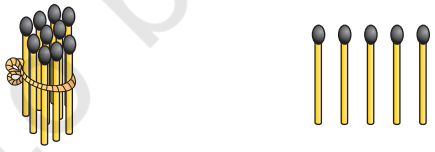

1 ten 4 ones = 14

14	14			

1 ten 5 ones = 15

15	15			

© NCERT not to be republished

Complete the table

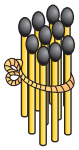

1 ten

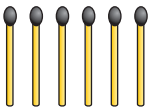

6 ones

= 16

16	16			

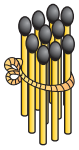

1 ten

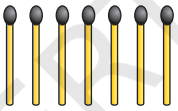

7 ones

= 17

17	17			

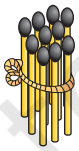

1 ten

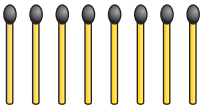

8 ones

= 18

18	18			

© NCERT not to be republished

Complete the table

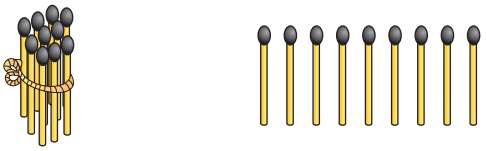

= 19

1 ten 9 ones

19	19			

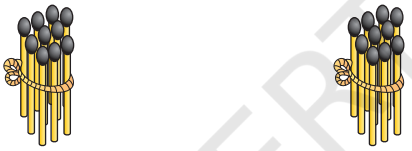

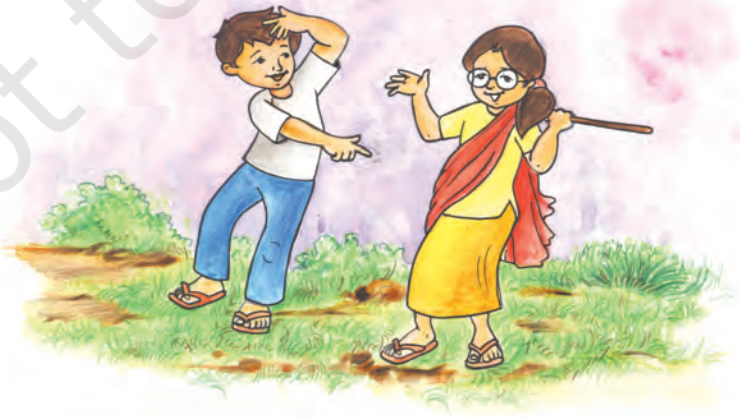

= 20

1 ten 1 ten 2 tens

20	20			

© NCERT not to be republished

Tick(✓) the group with more objects.

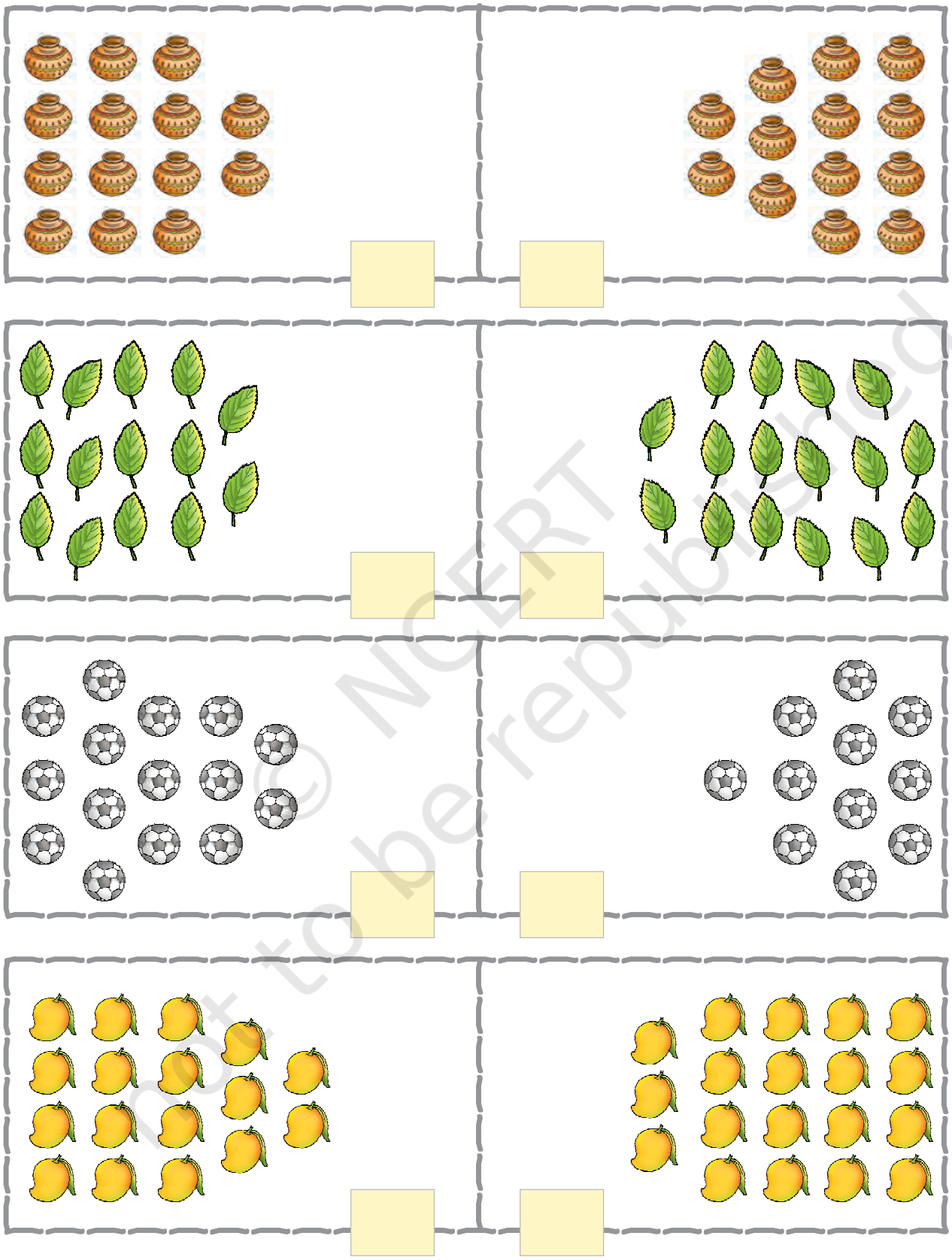

© NCERT not to be republished

Join in order.

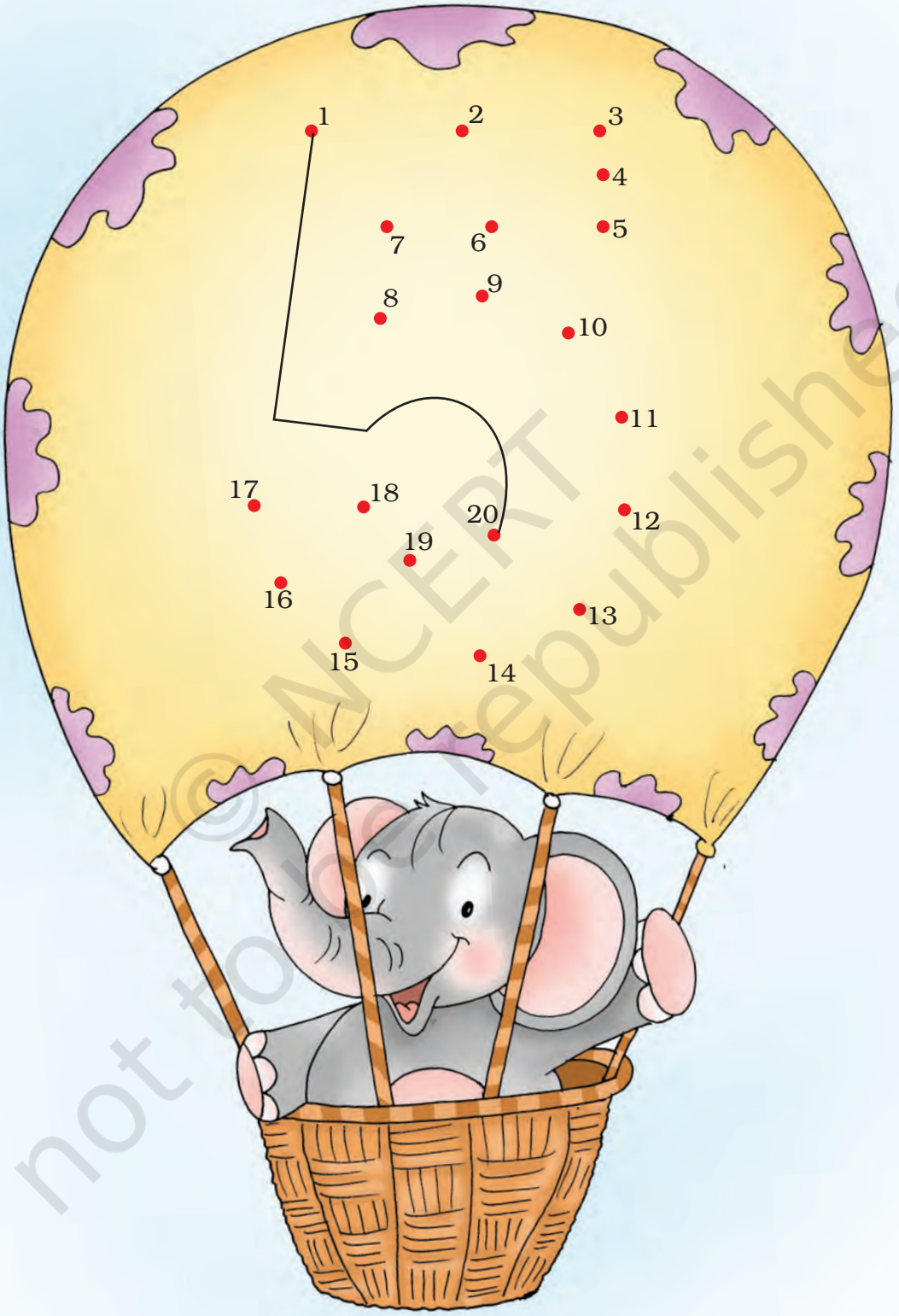

© NCERT not to be republished

Write the missing numbers.

10		12			15					

16		18

13		15

What comes after 18?

18		

What comes after 14?

14		

What comes before 16?

	16	17

Write numbers before and after 9?

	9	

Write numbers before and after 18?

	18	

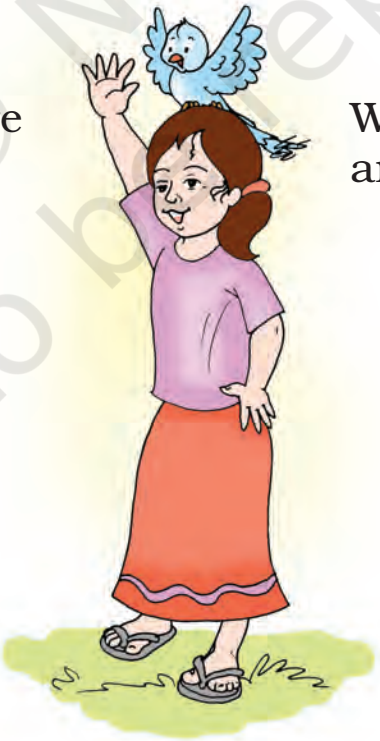

Write numbers before and after 10?

	10	

© NCERT not to be republished

Circle the bigger number.

11 13	13 15	18 8
12 8	17 7	11 10
16 6	1 11	9 19

Circle the smaller number.

20 10	6 4	10 12
11 9	5 15	12 2
16 17	9 10	15 13

© NCERT not to be republished

Circle the biggest number.

13	3	9	12	15	20
10	5	12	11	12	13
19	18	17	13	16	14

Circle the smallest number.

7	2	4	14	16	12
15	7	20	19	8	9
1	10	20	16	15	14

© NCERT not to be republished

Addition

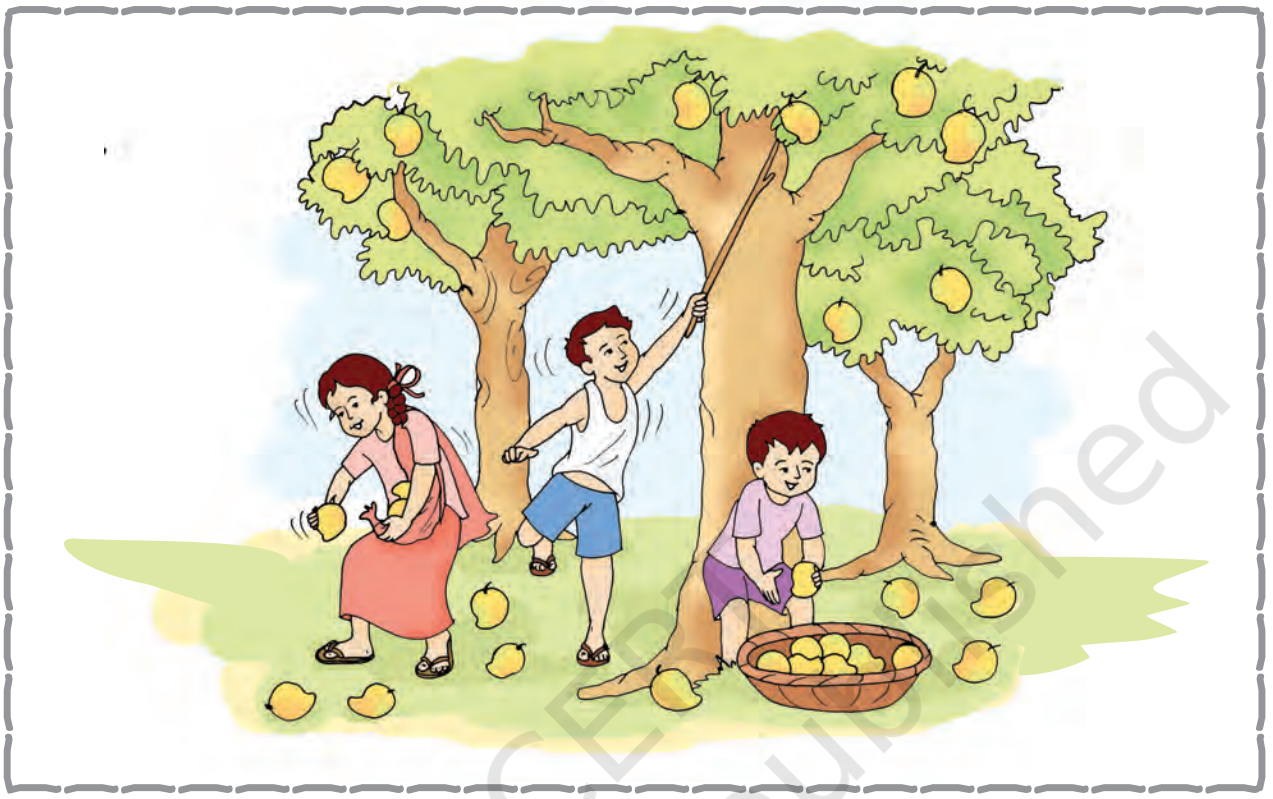

4 + 5 =

0 + 3 =

5 + 2 =

6 + 2 =

$$\begin{array}{r} 6 \\ +\ 2 \\ \hline \end{array} \qquad \begin{array}{r} 0 \\ +\ 5 \\ \hline \end{array} \qquad \begin{array}{r} 1 \\ +\ 7 \\ \hline \end{array}$$

© NCERT not to be republished

$\begin{array}{r} 8 \\ +\ 6 \\ \hline 14 \end{array}$ 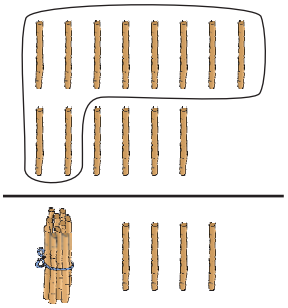	$\begin{array}{r} 12 \\ +\ 5 \\ \hline 17 \end{array}$ 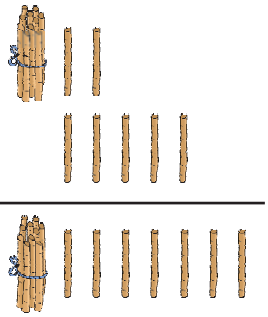

8 + 7 = ☐

9 + 9 = ☐

8 + 5 = ☐

6 + 7 = ☐

11 + 5 = ☐

4 + 12 = ☐

13 + 5 = ☐

0 + 14 = ☐

$\begin{array}{r} 5 \\ +\ 9 \\ \hline \square \end{array}$ $\begin{array}{r} 7 \\ +\ 8 \\ \hline \square \end{array}$ $\begin{array}{r} 5 \\ +\ 5 \\ \hline \square \end{array}$ $\begin{array}{r} 12 \\ +\ 7 \\ \hline \square \end{array}$

1. Rahul has 8 pencils. Sonu has 7 pencils. How many pencils do they have altogether?

2. Farida plucked 4 apples. Sita plucked 6 apples. Both put them together. How many apples are there now?

© NCERT not to be republished

Subtraction

7 – 4 = ☐

9 – 8 = ☐

2 – 2 = ☐

6 – 2 = ☐

$$\begin{array}{r} 8 \\ -\ 4 \\ \hline \square \end{array} \qquad \begin{array}{r} 6 \\ -\ 5 \\ \hline \square \end{array} \qquad \begin{array}{r} 4 \\ -\ 0 \\ \hline \square \end{array}$$

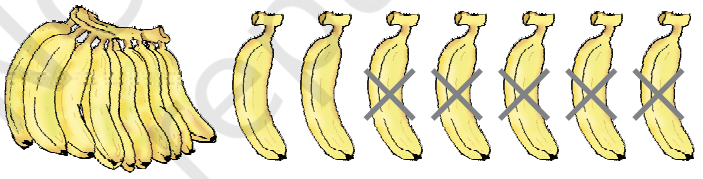

$$\begin{array}{r} 17 \\ -\ 5 \\ \hline 12 \end{array}$$

15 – 4 = ☐

17 – 2 = ☐

19 – 7 = ☐

12 – 1 = ☐

© NCERT not to be republished

18 – 8 = ☐

14 – 3 = ☐

17 – 5 = ☐

12 – 4 = ☐

11 – 1 = ☐

13 – 0 = ☐

$$\begin{array}{r} 17 \\ -\ 4 \\ \hline \square \end{array} \qquad \begin{array}{r} 18 \\ -\ 3 \\ \hline \square \end{array} \qquad \begin{array}{r} 15 \\ -\ 5 \\ \hline \square \end{array}$$

$$\begin{array}{r} 19 \\ -\ 8 \\ \hline \square \end{array} \qquad \begin{array}{r} 14 \\ -\ 4 \\ \hline \square \end{array} \qquad \begin{array}{r} 13 \\ -\ 6 \\ \hline \square \end{array}$$

1. Sohan's mother brought 9 bananas from the market. She gave 4 bananas to Sohan. How many bananas was she left with?

2. Rahim had 8 flowers. He put three flowers in a vase. How many flowers was he left with?

© NCERT not to be republished

Addition practice.

3 + 7 = ☐

7 + 6 = ☐

5 + 8 = ☐

9 + 2 = ☐

6 + 8 = ☐

8 + 7 = ☐

9 + 9 = ☐

4 + 8 = ☐

Subtraction practice.

13 – 7 = ☐

16 – 6 = ☐

15 – 3 = ☐

12 – 0 = ☐

19 – 6 = ☐

14 – 3 = ☐

17 – 4 = ☐

18 – 7 = ☐

© NCERT not to be republished